Cumulative Practice

Name: _____

Set 1: Teen Numbers

Color and write the ones.

1.

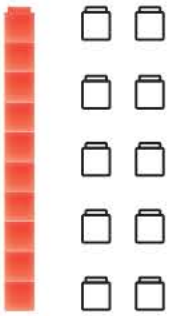

Show 14.

1 ten _____ ones

2.

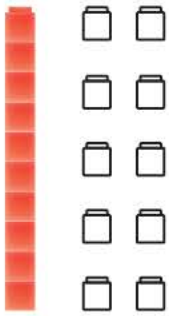

Show 17.

1 ten _____ ones

Set 2: Totals Greater than 10

Solve the problems.

1. 3 + 9 = _____
2. 6 + 5 = _____
3. 8 + 7 = _____
4. 9 + 4 = _____
5. 7 + 7 = _____
6. 9 + 9 = _____
7. 8 + 9 = _____
8. 4 + 8 = _____
9. 7 + 4 = _____

©Curriculum Associates, LLC Copying is not permitted.

Set 3: Make a Ten to Add

Complete the number bond and addition equations.

1.

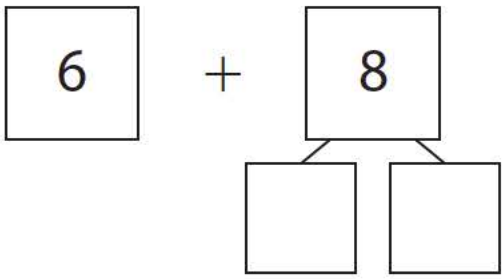

Find 6 + 8.

10 + ____ = ____

6 + 8 = ____

Set 4: Add Three Numbers

Solve the problems.

1. 8 birds are on the shore. 5 birds join them.
Then 5 more birds join them.
How many birds are on the shore now?

____ + ____ + ____ = ____

____ birds

2. 2 + 3 + 7 = ____

3. 2 + 5 + 8 = ____

4. 1 + 9 + 3 = ____

5. 4 + 8 + 6 = ____

©Curriculum Associates, LLC Copying is not permitted.

Center Activity 1.26 ★★

Add Three Numbers

Check Understanding

Jake has 3 cards. Ian has 6 cards. Beth has 4 cards. How many cards in all?

What You Need

- 4 game markers of one color
- 4 game markers of another color
- Game Board
- Recording Sheet

What You Do

1. Take turns. Pick an addition equation on the **Recording Sheet.**
2. Tell how you will group the numbers to add.
3. Add. Write the total. Your partner checks your answer.
4. Find that number on the **Game Board.** Put a game marker on it. The first player with 3 markers in a row wins.

1 + 4 + 9 = ?

10 + 4 = 14

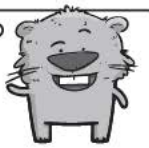

I can group 1 and 9 to make 10.

Go Further!

Add 3 + 5 + 4 + 6. Tell how you solved the problem.

Center Activity 1.26 ★★ Game Board

Player A _____

Player B _____

Add Three Numbers

14	15	16
12	Free	13
11	16	12

©Curriculum Associates, LLC
Copying permitted for classroom use.

Player A _____

Player B _____

Add Three Numbers

8 + 2 + 4 = _____	1 + 9 + 2 = _____
5 + 6 + 5 = _____	2 + 7 + 3 = _____
4 + 1 + 6 = _____	6 + 7 + 3 = _____
9 + 1 + 5 = _____	3 + 3 + 7 = _____

©Curriculum Associates, LLC
Copying permitted for classroom use.