UNIT 1

Cumulative Practice

Name: _____

Set 1: Add Within 5

Write an equation for each 5-frame.

1. 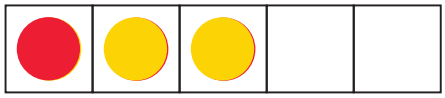

_____ + _____ = _____

2. 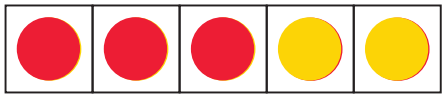

_____ + _____ = _____

Set 2: Add Within 10

Write an equation for each 10-frame.

1. 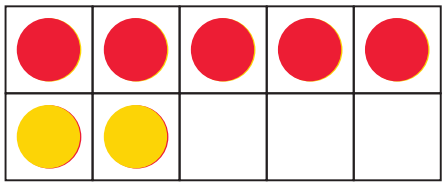

_____ + _____ = _____

2. 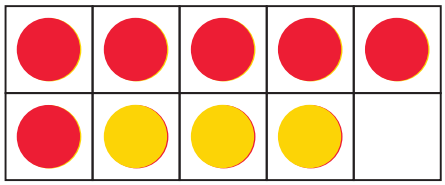

_____ + _____ = _____

©Curriculum Associates, LLC Copying is not permitted.

Downloaded by A. Longlet. This resource expires on 6/30/2024.

Set 3: Subtract Within 5

Write an equation for each 5-frame.

1. 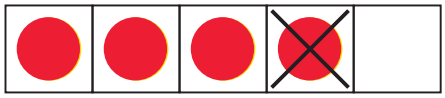

_____ – _____ = _____

2. 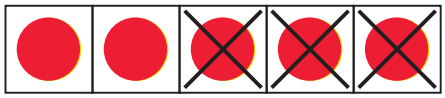

_____ – _____ = _____

Set 4: Subtract Within 10

Write an equation for each 10-frame.

1. 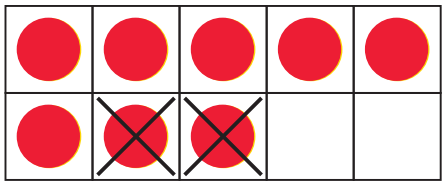

_____ – _____ = _____

2. 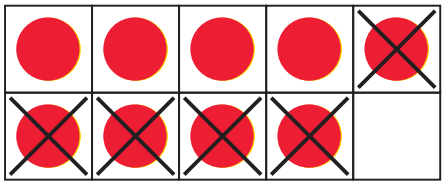

_____ – _____ = _____

©Curriculum Associates, LLC Copying is not permitted.

Downloaded by A. Longlet. This resource expires on 6/30/2024.

Name: _____

Set 5: Find the Missing Part of 10

Fill in the 10-frames. Complete the equations.

1. 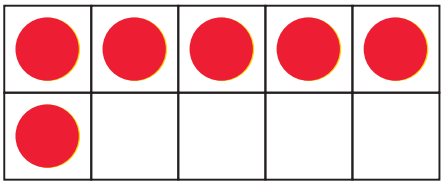

   6 + _____ = _____

2. 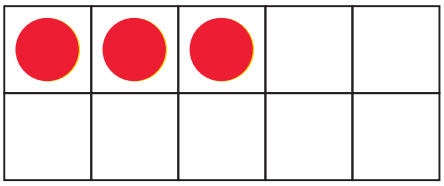

   3 + _____ = _____

Set 6: Make Teen Numbers

Fill in the number bonds.

1. 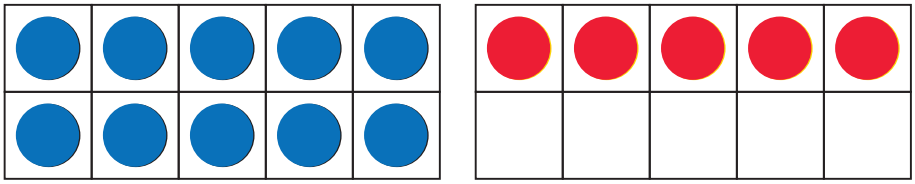

   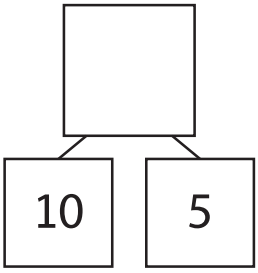

2. 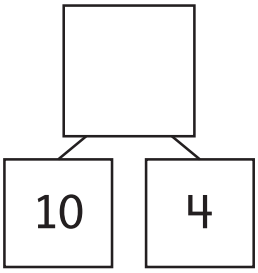

3. 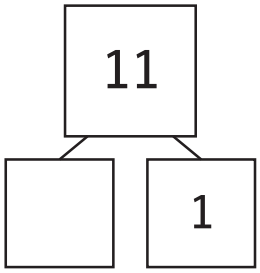

4. 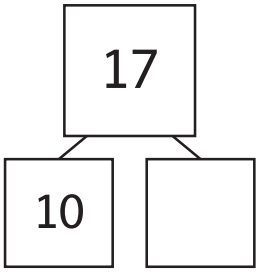

©Curriculum Associates, LLC Copying is not permitted.

Downloaded by A. Longlet. This resource expires on 6/30/2024.

Set 7: Count by Tens and Ones

Circle the total number of objects.

1

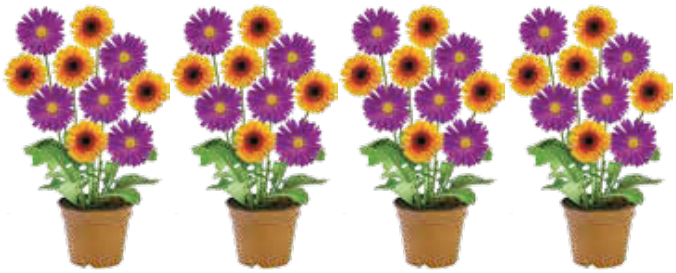

20 30 40

2

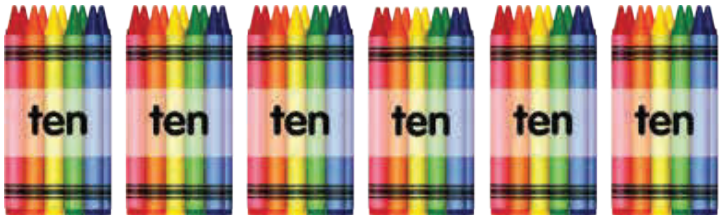

50 60 70

Circle the number that belongs in each list.

3 76 77 78 ☐

79 80 88

4 55 56 ☐ 58

57 59 66

5 66 ☐ 68 69

64 65 67

6 ☐ 41 42 43

30 39 40

Cross out the incorrect number on the number path.

7

	44	45	46	47	48	49	55	

©Curriculum Associates, LLC Copying is not permitted.

Downloaded by A. Longlet. This resource expires on 6/30/2024.